2025-2026 Spring
AE104 PH-2

Res. Asst. Burak ÇİFTCİOĞLU

18.05.2026

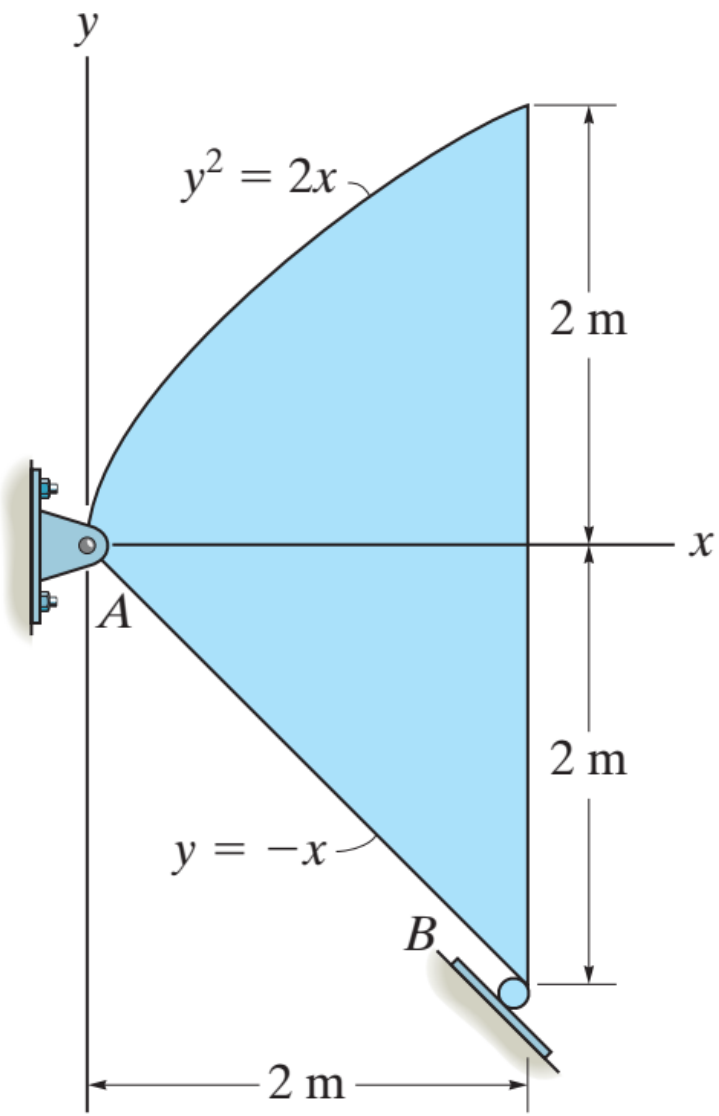

The steel plate is 0.3 m thick and has a density of 7850 kg/m^3. Determine the location of its center of mass. Also find the reactions at the pin and roller support.

Ans. CG is located at (1.257, 0.143) m. A_x = 33.88 kN, A_y = 73.94 kN and N_B = 47.92 kN

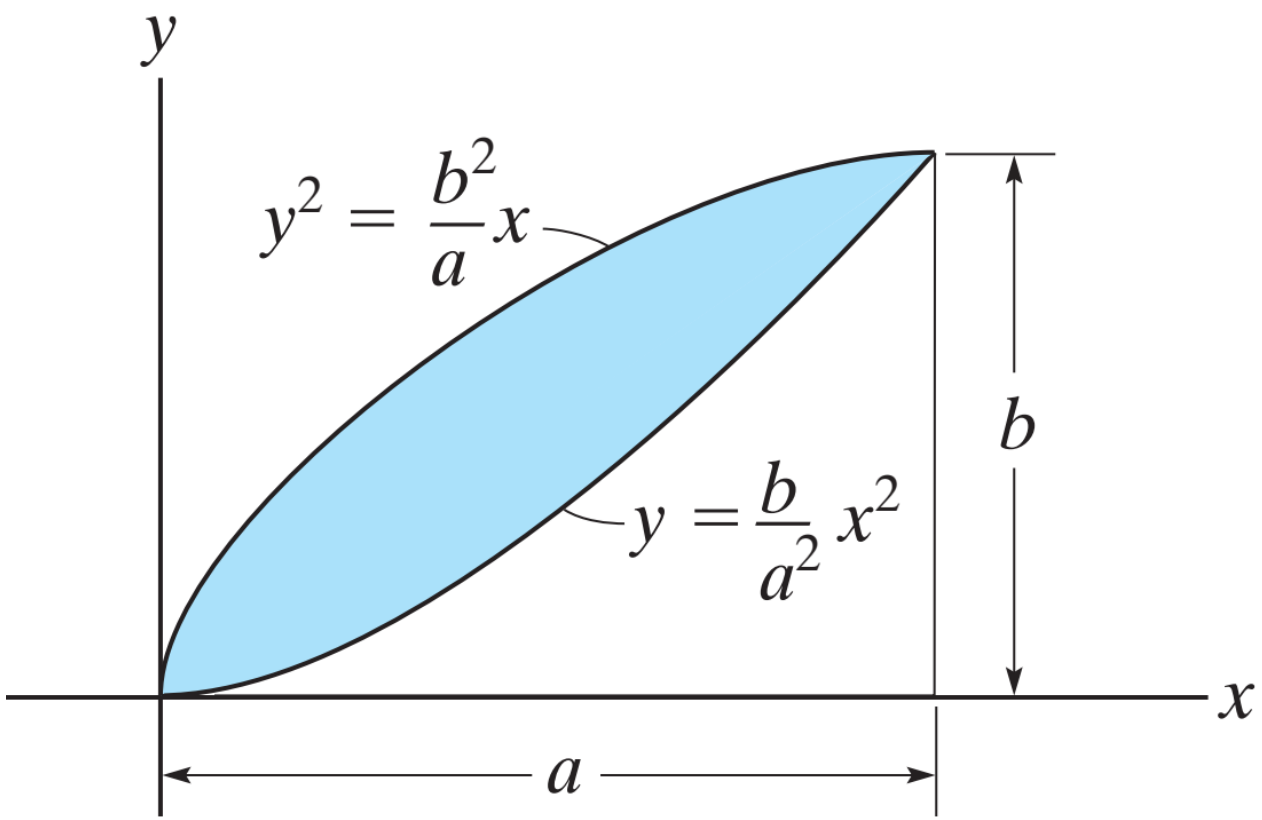

Determine the moment of inertia for the shaded area about the x axis.

Ans. $I_{xx} = \frac{3ab^3}{35}$

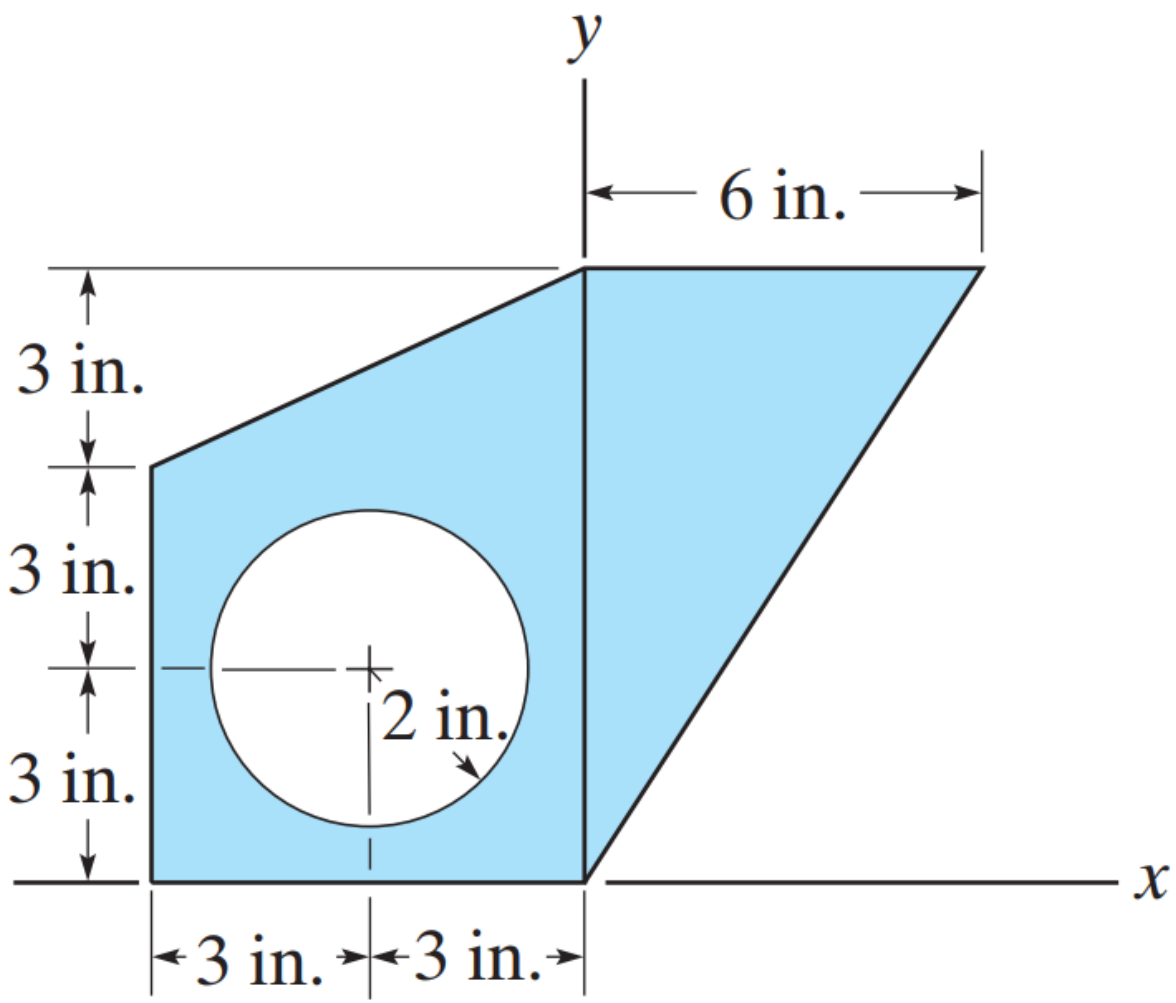

Determine the moment of inertia for the shaded area about the y axis.

Ans. $I_{yy} = 522.3\ in^4$

FIGURE	CENTROID	AREA MOMENTS OF INERTIA
Rectangular Area 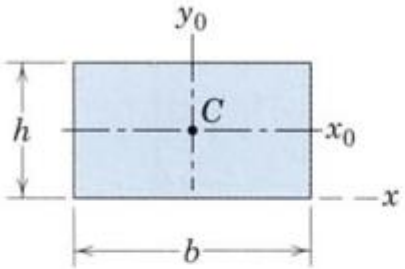	—	$I_x = \frac{bh^3}{3}$ $\bar{I}_x = \frac{bh^3}{12}$ $\bar{I}_z = \frac{bh}{12}(b^2 + h^2)$
Triangular Area 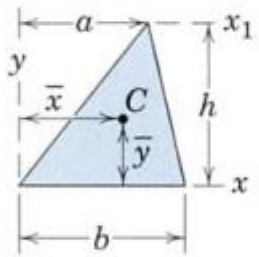	$\bar{x} = \frac{a+b}{3}$ $\bar{y} = \frac{h}{3}$	$I_x = \frac{bh^3}{12}$ $\bar{I}_x = \frac{bh^3}{36}$ $I_{x_1} = \frac{bh^3}{4}$
Area of Elliptical Quadrant 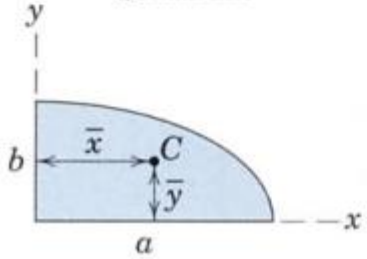	$\bar{x} = \frac{4a}{3\pi}$ $\bar{y} = \frac{4b}{3\pi}$	$I_x = \frac{\pi ab^3}{16}, \quad \bar{I}_x = \left(\frac{\pi}{16} - \frac{4}{9\pi}\right)ab^3$ $I_y = \frac{\pi a^3 b}{16}, \quad \bar{I}_y = \left(\frac{\pi}{16} - \frac{4}{9\pi}\right)a^3 b$ $I_z = \frac{\pi ab}{16}(a^2 + b^2)$

FIGURE	CENTROID	AREA MOMENTS OF INERTIA
Circular Area 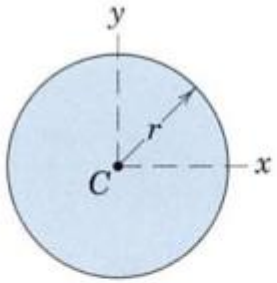	—	$I_x = I_y = \frac{\pi r^4}{4}$ $I_z = \frac{\pi r^4}{2}$
Semicircular Area 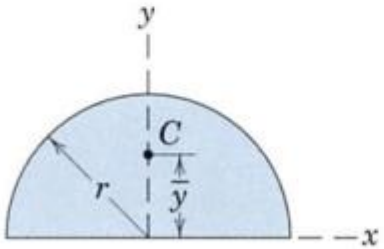	$\bar{y} = \frac{4r}{3\pi}$	$I_x = I_y = \frac{\pi r^4}{8}$ $\bar{I}_x = \left(\frac{\pi}{8} - \frac{8}{9\pi}\right) r^4$ $I_z = \frac{\pi r^4}{4}$

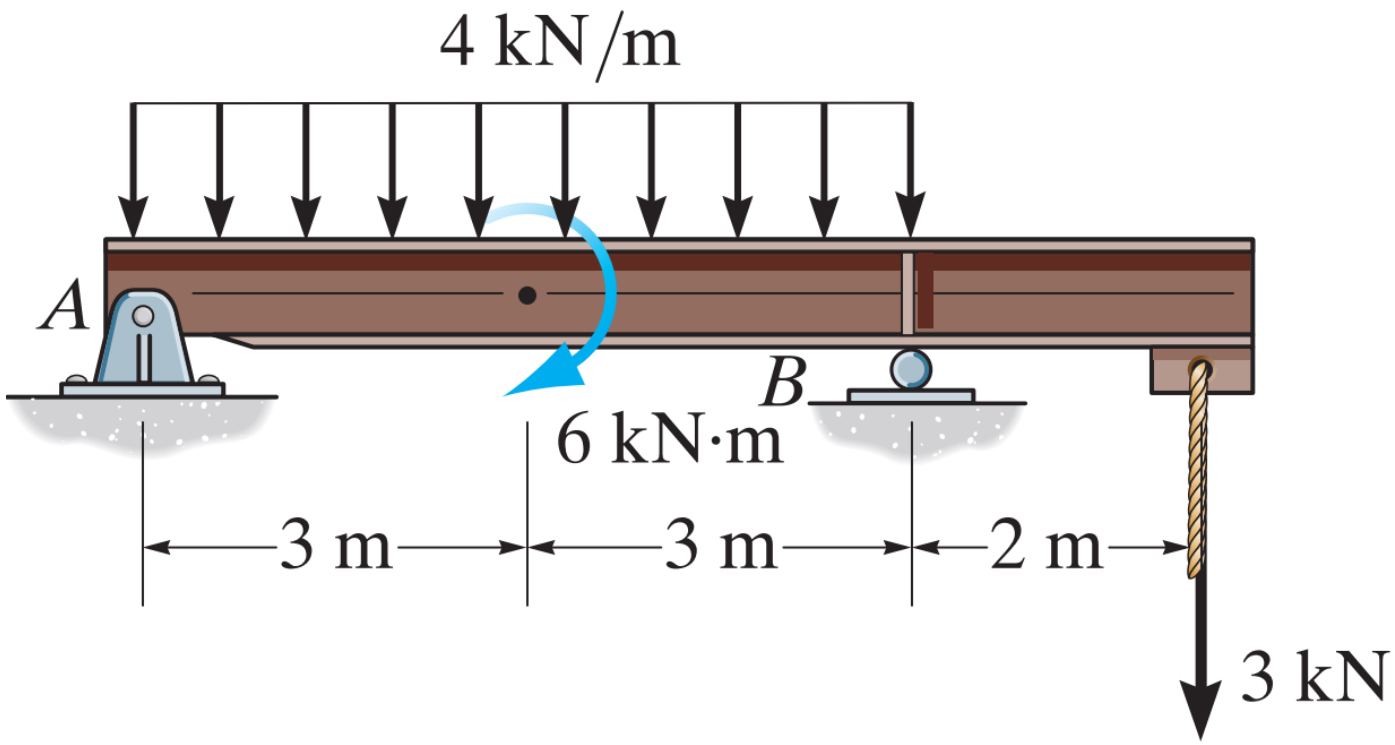

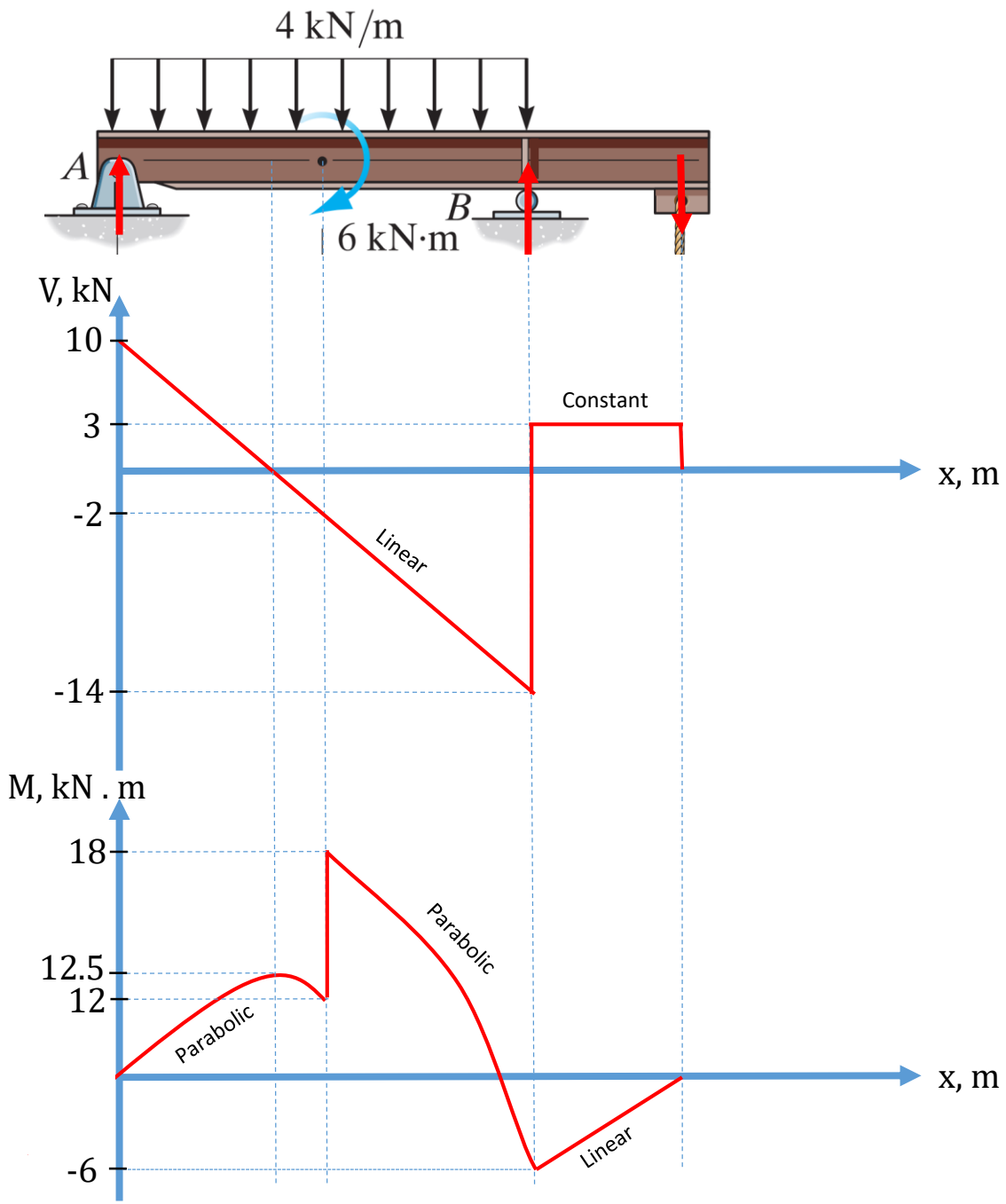

Draw the shear force and bending moment diagrams for the beam.

4 kN/m
A
B
6 kN·m
V, kN
10
3
-2
-14
Constant
Linear
x, m
M, kN . m
18
12.5
12
-6
Parabolic
Parabolic
Linear
x, m

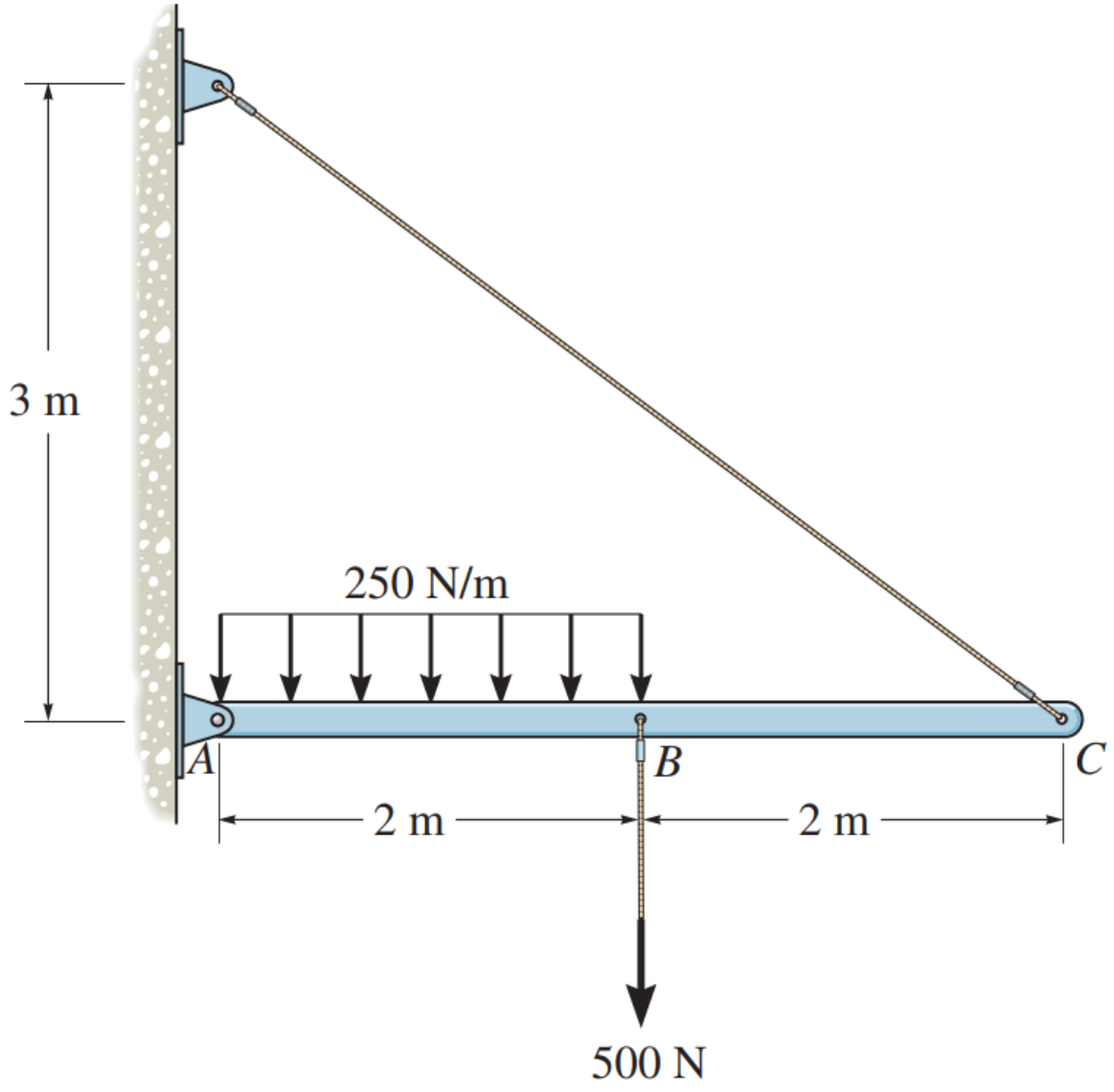

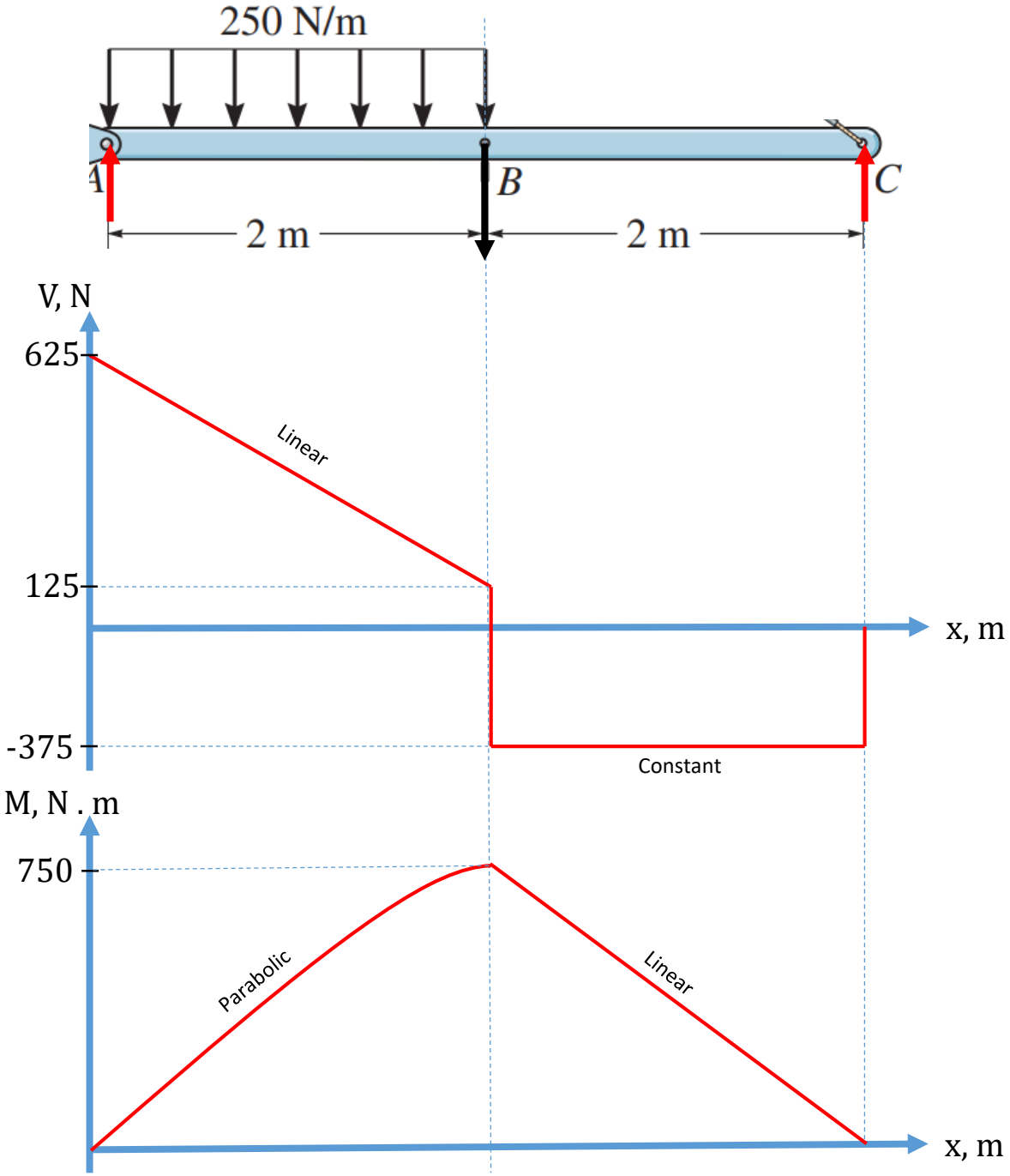

Draw the shear force and bending moment diagrams for the beam. Also find the shear force and bending moment at points x =1.2 m and x = 2.8 m (to the right of the point A).

Ans. At x=1.2: V=325 N and M=570 N.m
At x=2.8: V=-375 N and M=450 N.m

Thanks for listening.

You can contact with me via e-mail: ciftcioglu@gantep.edu.tr

or by visiting my office: HUBF/Room 105